Ex 34 - Reaction Profile diagrams

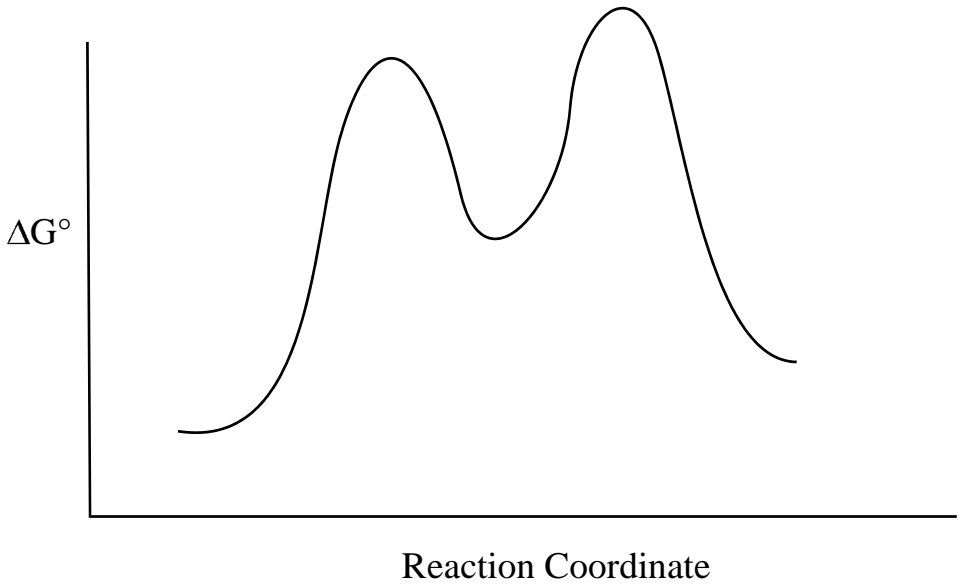

Question One

Answer the following questions about the reaction with the following reaction profile diagram.

How many steps?	2 steps
Which step is rate-determining?	The first step.
Reactant or product favoured?	Reactant favoured.

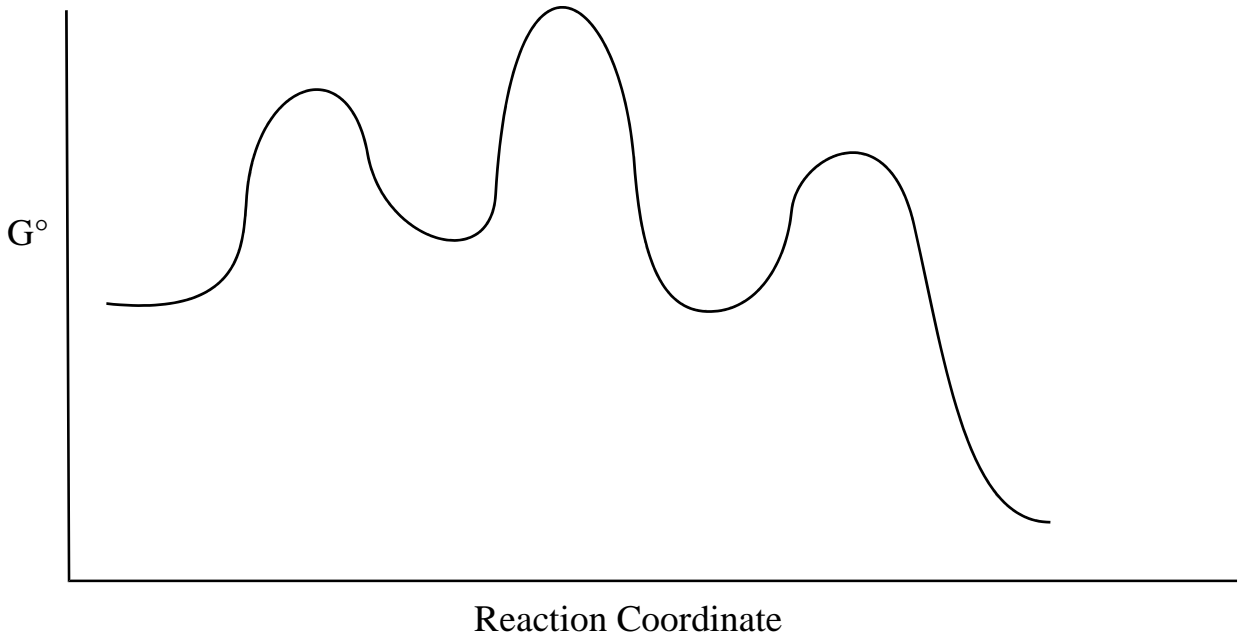

Question Two

Sketch a reaction profile diagram for a reaction that has three steps,the second of which is rate determing, and is product favoured.

Question Three

Sketch a reaction profile diagram for the following process, used to prepare alkyl bromides from alkenes.

1)

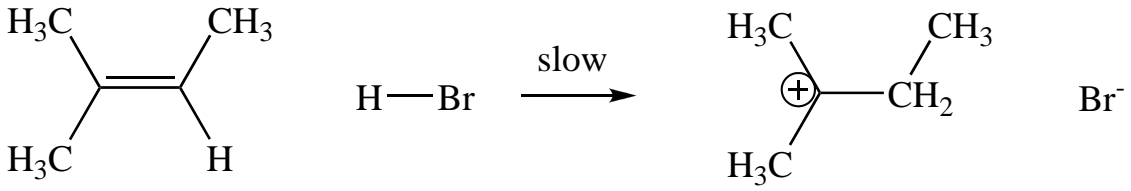

2)

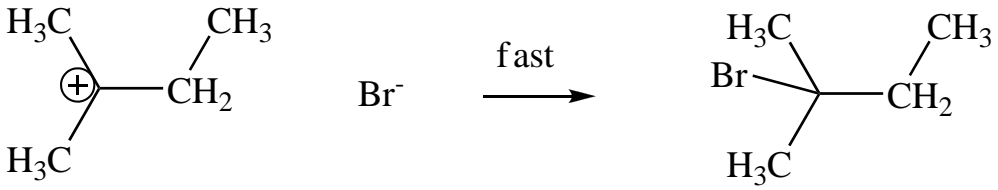

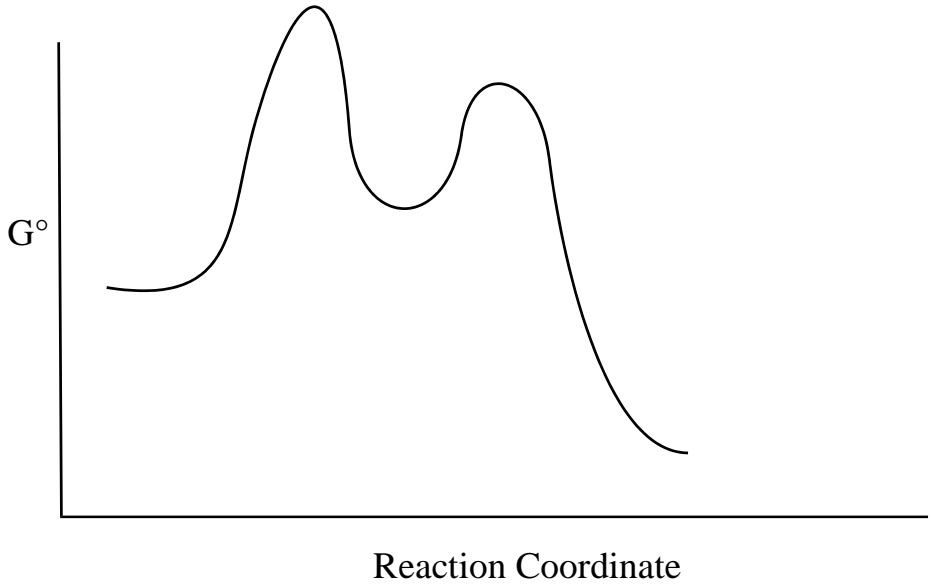